Print and cut out

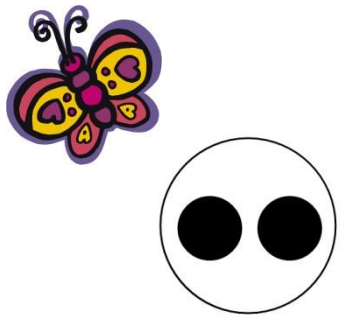

www.basic-math-explained.com

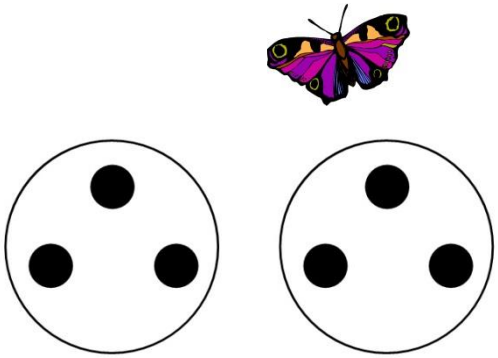

www.basic-math-explained.com

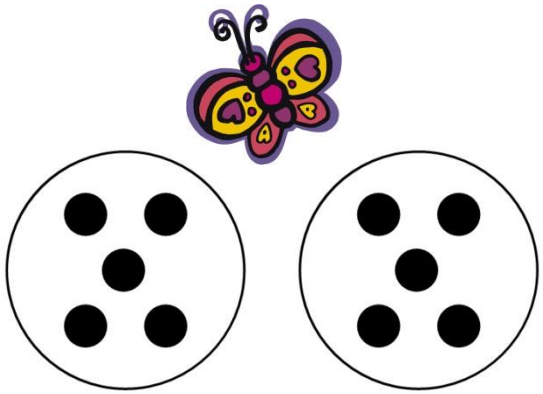

www.basic-math-explained.com

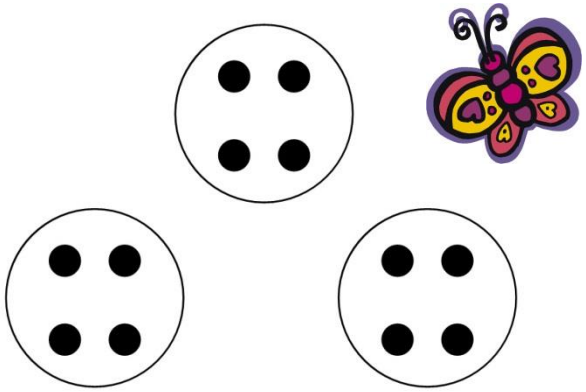

www.basic-math-explained.com

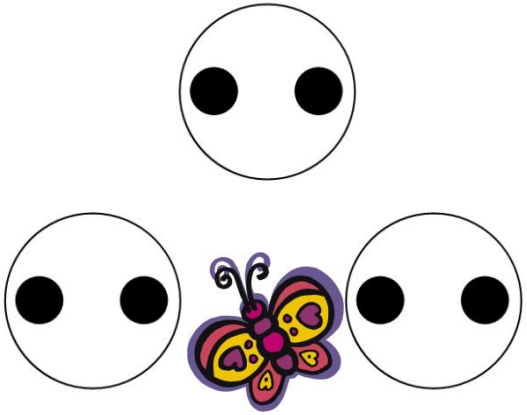

www.basic-math-explained.com

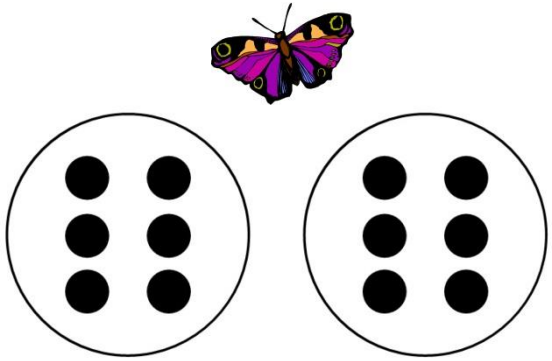

www.basic-math-explained.com

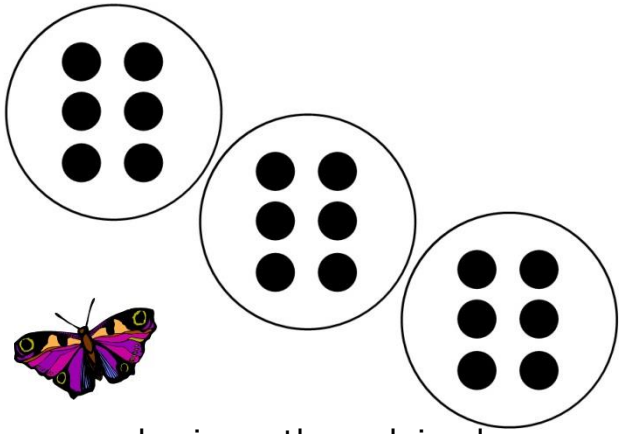

www.basic-math-explained.com

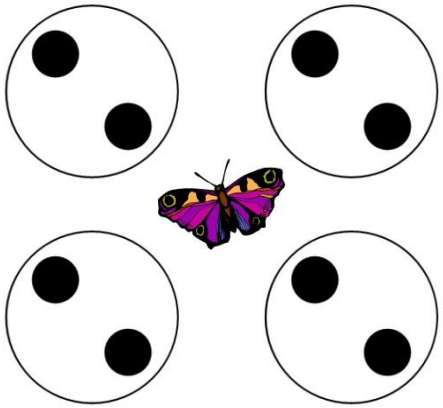

www.basic-math-explained.com

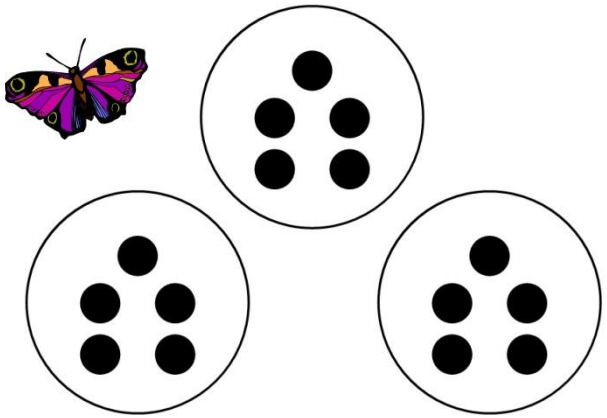

www.basic-math-explained.com

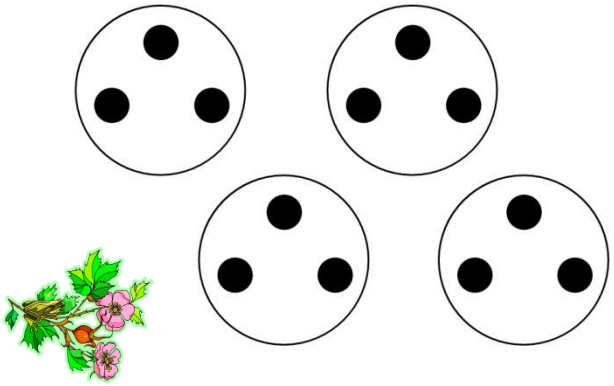

www.basic-math-explained.com

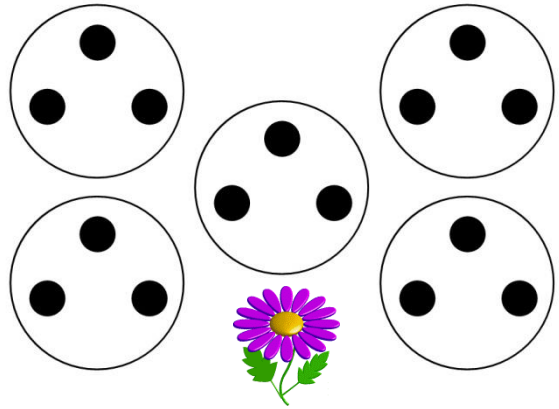

www.basic-math-explained.com

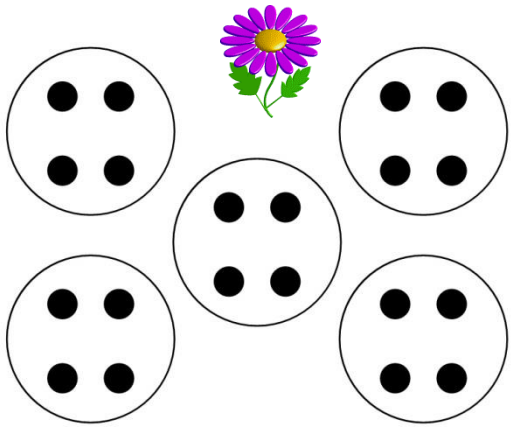

www.basic-math-explained.com

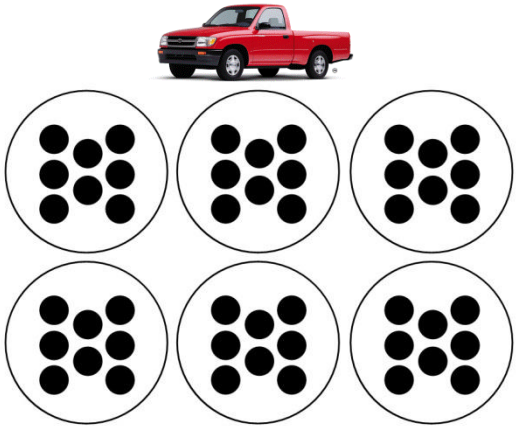

www.basic-math-explained.com

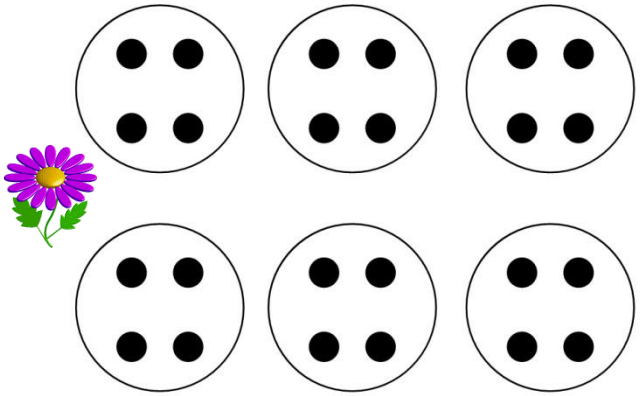

www.basic-math-explained.com

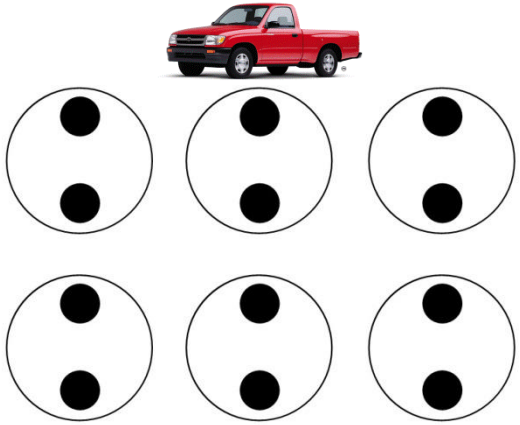

www.basic-math-explained.com

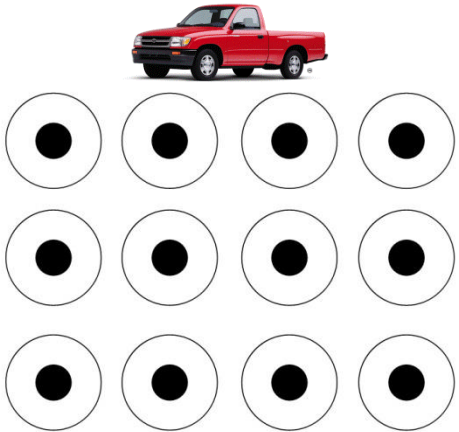

www.basic-math-explained.com

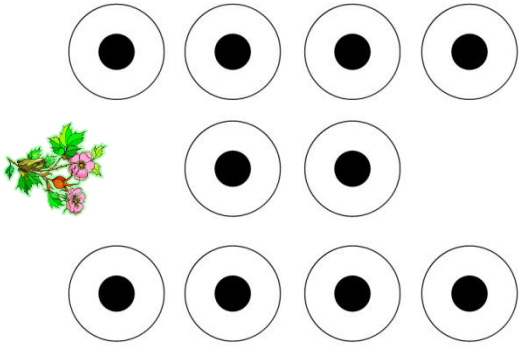

www.basic-math-explained.com

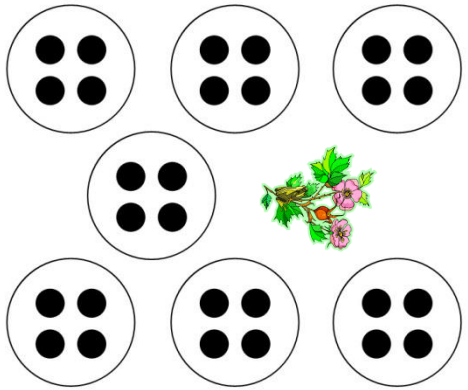

www.basic-math-explained.com

Instructions

1. Take a card.
2. Write a multiplication expression. See the example below.

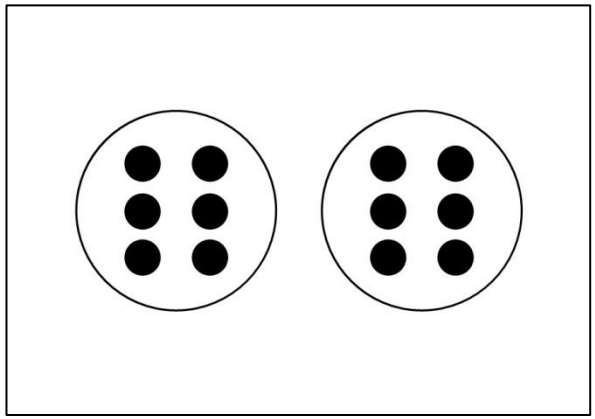

2 groups of 6 dots

6 + 6 =

2 x 6 =

3. Count all the dots and fill in the answers.

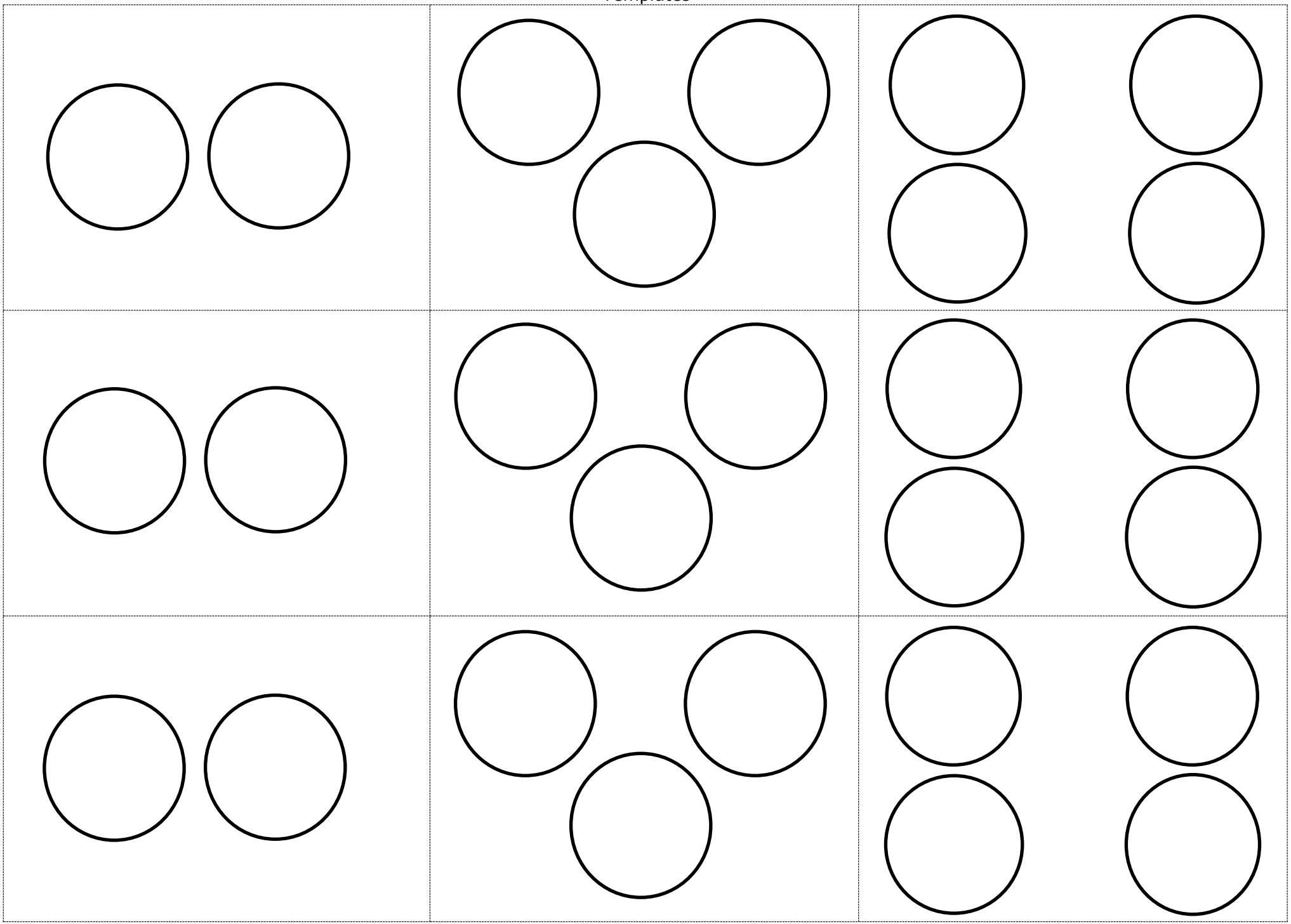

Templates